Grade 2
Remote Learning
Take Home Pack

It is recommended that each day consists of:

- 45-60 minutes of literacy activities (reading and writing)
- 30-45 minutes of numeracy activities
- 30-45 minutes Additional learning areas, play-based learning and physical activity

Contact Emails:

2JK	Miss Jess Kerlin	Jessica.Kerlin@hestalbanssth.catholic.edu.au
2JM	Miss Julie Murnane	Julie.Murnane@hestalbanssth.catholic.edu.au
2TT	Miss Thy Tran	Thy.Tran@hestalbanssth.catholic.edu.au

Term 2 Week 8

Name: _____

Grade: 2____

Monday 7th June, 2021

Reading

Watch the video of The Three BIlly Goats Gruff: https://youtu.be/wYwunaYUS0Q. You can read a different version here. We will use this story for most of the week. After reading or watching the story video, complete the worksheet on the next page.

The Three Billy Goats Gruff

Once upon a time, there were three Billy Goats Gruff who lived in a valley. One day, they saw a field of sweet, green grass, but to get there they had to cross a bridge and underneath there lived a terrible, grumpy troll. The three goats made a plan.

The smallest Billy Goat Gruff came to the bridge. "Who's that trip trapping over my bridge?" growled the troll.

"It's only me, the little Billy Goat Gruff," said the smallest goat.

"Then I'm going to eat you up!" roared the troll.

"Don't eat me, I'm much too little," said the smallest Billy Goat Gruff. "My brother is coming after me and he is much bigger." So the troll waited for him.

Next, the medium-sized Billy Goat Gruff came over the bridge. "Who's that trip trapping over my bridge?" growled the troll.

"It's only me, the medium-sized Billy Goat Gruff," said the goat.

"Then I'm going to eat you up!" roared the troll.

"Don't eat me, I'm much too little," said the medium-sized Billy Goat Gruff. "My brother is coming after me and he is much bigger." So the troll waited for him.

Soon, the biggest Billy Goat Gruff came over the bridge.

"Who's that trip trapping over my bridge?" growled the troll.

"It's me. Big Billy Goat Gruff," said the goat.

"Then I'm going to eat you up!" roared the troll.

"Oh no you won't!" shouted the biggest goat, and he charged at the troll. Smack! He butted him right over the edge of the bridge. The troll fell into the river and was never seen again.

The big Billy Goat Gruff joined his brothers. They found their field of sweet, green grass and ate lots.

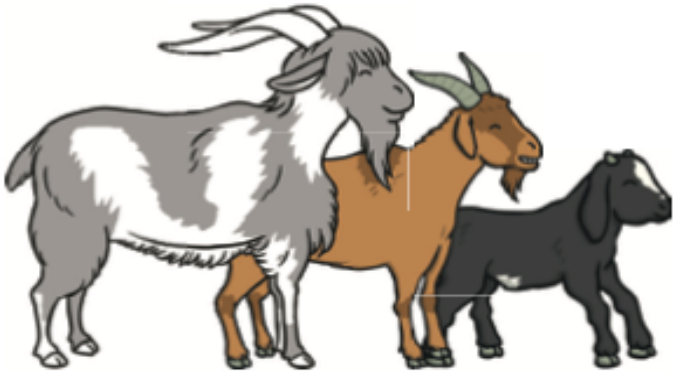

Favourite Character

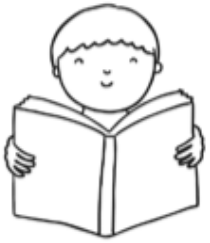

Draw a picture of your favourite character from the book.

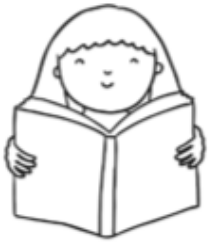

Why is this your favourite character?

Why is this character important?

twinkl www.twinkl.co.uk

Writing

The Facts On Facts!

Informative texts contain facts. Facts are true statements about the topic that can be proven. For example…

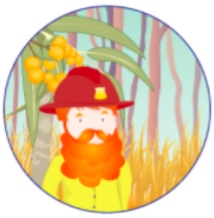

Fire fighters fight fires.

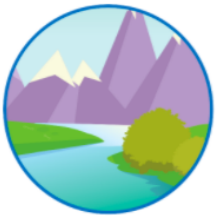

A mountain is a landform.

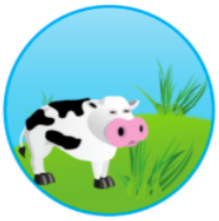

Cows eat grass.

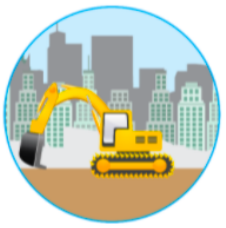

Diggers are big machines.

Write down any 2 facts that you know:

1. _____

2. _____

Next, watch the Fact or Opinion for Kids video on YouTube.

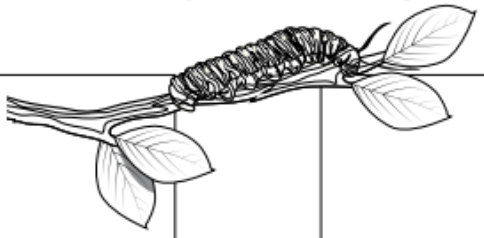

Sort out the statements below into Facts or Opinions about Caterpillars.

Facts and Opinions - Caterpillars

Facts	Opinions

Caterpillars like salami more than apples.	Caterpillars come from eggs.
Caterpillars build cocoons.	All butterflies are beautiful.
Caterpillars eat leaves.	Caterpillars are greedy insects.
Caterpillars like sunny days.	Caterpillars turn into butterflies.

Maths

Warm up

Addition

Round 1	Round 2	Round 3
1. 1 + 3 =	1. 4 + 9 =	1. 9 + 4 =
2. 3 + 3 =	2. 9 + 4 =	2. 6 + 5 =
3. 6 + 1 =	3. 5 + 1 =	3. 8 + 6 =
4. 3 + 8 =	4. 6 + 4 =	4. 7 + 3 =
5. 2 + 5 =	5. 8 + 1 =	5. 4 + 2 =
6. 8 + 1 =	6. 2 + 5 =	6. 6 + 1 =
7. 2 + 5 =	7. 8 + 7 =	7. 6 + 7 =
8. 2 + 1 =	8. 9 + 9 =	8. 8 + 8 =
9. 5 + 2 =	9. 6 + 5 =	9. 1 + 9 =
10. 7 + 2 =	10. 3 + 6 =	10. 5 + 6 =
11. 1 + 2 =	11. 1 + 4 =	11. 4 + 5 =
12. 4 + 9 =	12. 8 + 2 =	12. 7 + 2 =
13. 4 + 8 =	13. 2 + 3 =	13. 9 + 3 =
14. 8 + 6 =	14. 5 + 8 =	14. 6 + 6 =
15. 1 + 7 =	15. 4 + 8 =	15. 3 + 4 =
16. 6 + 9 =	16. 4 + 8 =	16. 5 + 9 =
17. 9 + 4 =	17. 1 + 2 =	17. 8 + 9 =
18. 9 + 6 =	18. 3 + 7 =	18. 7 + 8 =
19. 5 + 7 =	19. 7 + 3 =	19. 9 + 7 =
20. 7 + 4 =	20. 7 + 6 =	20. 5 + 5 =
Time: _____	Time: _____	Time: _____
Errors: _____	Errors: _____	Errors: _____

2D Shapes

1. Watch this video (it will help you with the activity): https://www.youtube.com/watch?v=5uWQR6EhKlI
2. Complete this worksheet about 2D shapes. When you have finished, find different shapes around your house that match the shapes on the sheet and take a photo of them on ClassDojo.

Name the 2D Shape

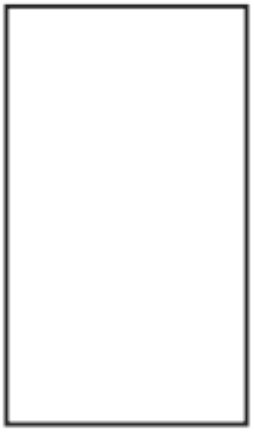

Number of sides _____

Name _____

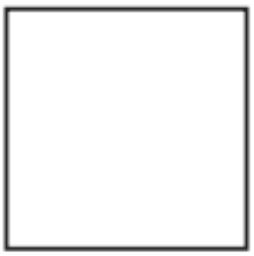

Number of sides _____

Name _____

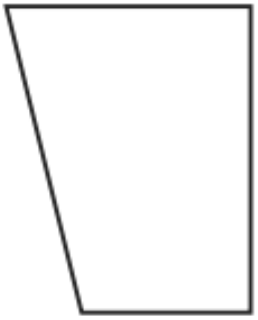

Number of sides _____

Name _____

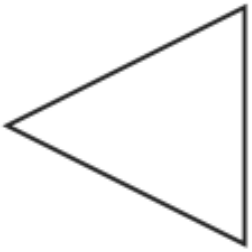

Number of sides _____

Name _____

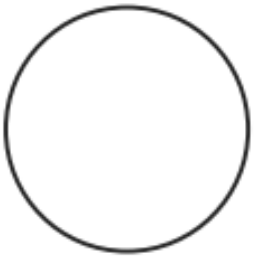

Number of curved sides _____

Name _____

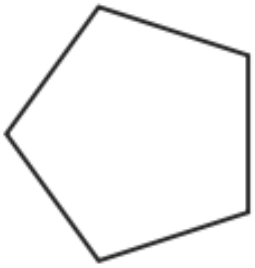

Number of sides _____

Name _____

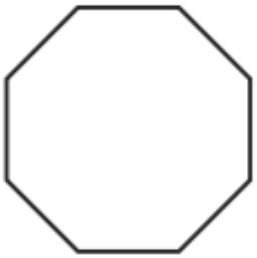

Number of sides _____

Name _____

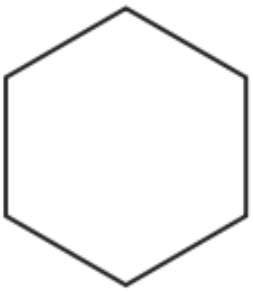

Number of sides _____

Name _____

Religion

Saints

Watch any 2 videos about Saints of your choice:

1. **Saint Margaret:** https://www.youtube.com/watch?v=Db59POgZHT8 (start at 1:08)
2. **Saint John of the Cross** https://www.youtube.com/watch?v=o6gjUbs5iZ4 (start at 1:00)
3. **Saint Anastasia** https://www.youtube.com/watch?v=o__CU0TOPBw (start at 0:20)
4. **Saint Blaise** https://www.youtube.com/watch?v=g7Tkqj4r2zY (start at 1:25)
5. **Saint Vincent de Paul** https://www.youtube.com/watch?v=0RHBqt3nads (start at 1:27)

Write 5 interesting facts about the two Saints you have learnt about.

Saint _____

1. _____

_____.

2. _____

_____.

3. _____

_____.

4. _____

_____.

5. _____

_____.

Saint _____

1. _____

_____.

2. _____

_____.

3. _____

_____.

4. _____

_____.

5. _____

_____.

Tuesday 8th June, 2021

Reading

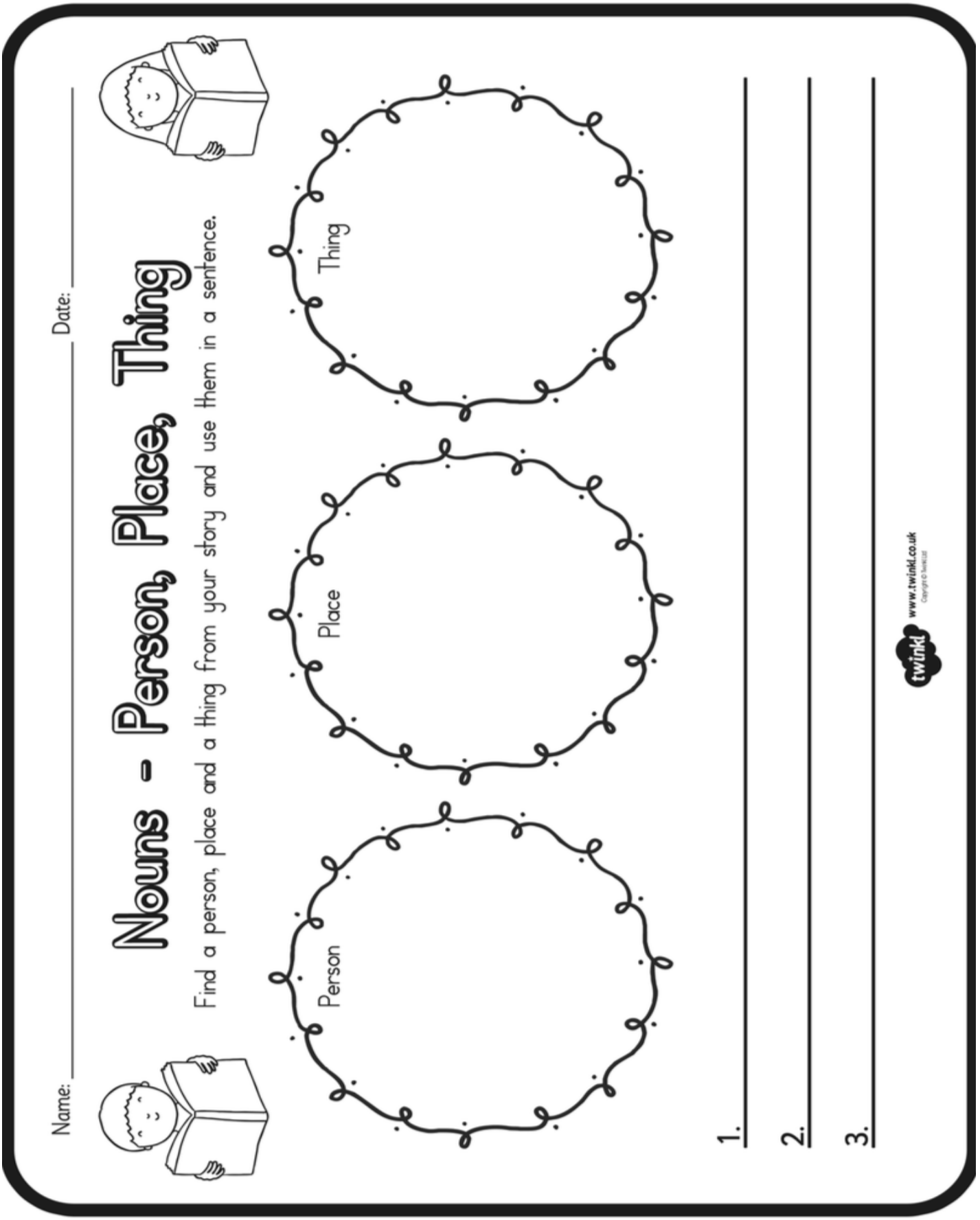

Watch the story of the Three Billy Goats Gruff again (https://youtu.be/wYwunaYUS0Q) and complete this activity about NOUNS. Remember a noun can be a PERSON, a PLACE or a THING.

Name: _____ Date: _____

Nouns - Person, Place, Thing

Find a person, place and a thing from your story and use them in a sentence.

Person

Place

Thing

1. _____

2. _____

3. _____

www.twinkl.co.uk

Writing

Remember:

A **fact** is something that you can prove.

An **opinion** is something that you think.

Fact and Opinion

Fact	Opinion

Sort these statements into the correct sections for Facts and Opinions.

Spiders are scary.	Spiders have eight legs.
Caterpillars turn into butterflies.	Butterflies are so beautiful.
Ladybirds are very friendly.	Ladybirds eat aphids.
Stick insects can regrow broken limbs.	Stick insects are the best at hiding.

Write down any 3 more FACTS about minibeasts:

1. _____

2. _____

3. _____

Maths

Warm up

Subtraction

Round 1	Round 2	Round 3
1. 9 – 3 =	1. 8 – 3 =	1. 9 – 6 =
2. 5 – 3 =	2. 9 – 3 =	2. 5 – 4 =
3. 4 – 1 =	3. 4 – 2 =	3. 4 – 2 =
4. 3 – 2 =	4. 7 – 2 =	4. 4 – 2 =
5. 5 – 4 =	5. 5 – 2 =	5. 7 – 3 =
6. 9 – 1 =	6. 6 – 6 =	6. 1 – 1 =
7. 3 – 1 =	7. 3 – 1 =	7. 9 – 0 =
8. 8 – 5 =	8. 2 – 0 =	8. 4 – 1 =
9. 4 – 2 =	9. 4 – 3 =	9. 8 – 7 =
10. 5 – 4 =	10. 7 – 2 =	10. 7 – 3 =
11. 6 – 5 =	11. 8 – 5 =	11. 3 – 1 =
12. 6 – 3 =	12. 5 – 4 =	12. 7 – 2 =
13. 9 – 8 =	13. 9 – 3 =	13. 6 – 0 =
14. 7 – 6 =	14. 6 – 5 =	14. 2 – 1 =
15. 2 – 1 =	15. 5 – 1 =	15. 5 – 4 =
16. 9 – 9 =	16. 3 – 1 =	16. 3 – 2 =
17. 8 – 4 =	17. 1 – 1 =	17. 6 – 2 =
18. 4 – 2 =	18. 8 – 6 =	18. 5 – 5 =
19. 2 – 1 =	19. 9 – 4 =	19. 8 – 3 =
20. 7 – 4 =	20. 4 – 3 =	20. 6 – 6 =
Time: _____	Time: _____	Time: _____
Errors: _____	Errors: _____	Errors: _____

2D Shapes

Watch this video of Jack Hartmann: https://www.youtube.com/watch?v=svrkthG2950

2D Shapes: Sides

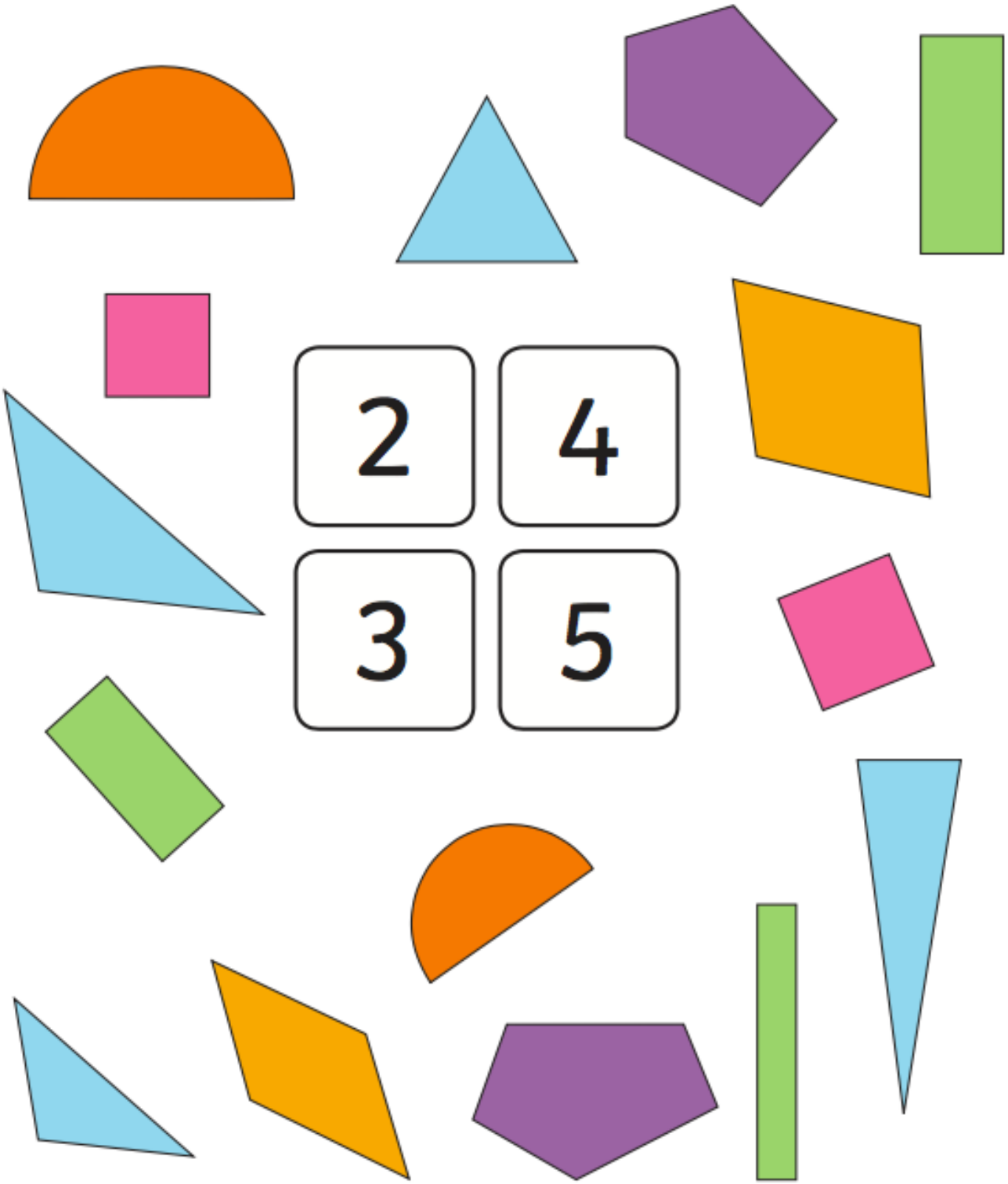

Count all the sides on the shape and then draw a line connecting it to the correct number.

Religion

1. Choose one of the Saints you learnt about yesterday.
2. Make a poster. Don't forget to write their name, draw a picture and write why you chose them.

Wednesday 9th June, 2021

Reading

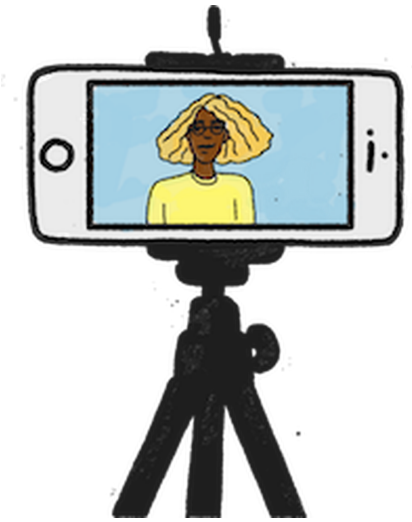

You need to choose a book to **read** from EPIC or a book from home.

How to use EPIC: 1. Click on the link: https://www.getepic.com/ 2. Enter your Class Code 3. Find your name 4. Pick a book to read!!	**Class Codes:** **2JM:** jys4044 **2JK:** ets6966 **2TT:** lqc4914

Your task is to **record a video** of yourself **reading a book** and upload it onto the **Student Portfolio** on ClassDojo.

Here is what you MUST include/do in your video:

- Go to a quiet space and place your camera down while you record.
- Say the **TITLE** of the book
- Say the **AUTHOR** of the book
- Read with expression!
    - You could practise a few times before filming to make sure that you can read smoothly and can say the words correctly and with expression.

Complete your specialist activities. These are posted on ClassDojo by your specialist teachers.

Physical Education

Music

Art

Chinese

Commonly Misspelt Words 1

a	d	e	w	o	l	l	a	t	r	e	y
b	e	l	i	e	v	e	t	s	m	f	j
y	z	a	b	c	c	d	b	a	g	h	k
k	l	m	n	a	e	r	e	f	w	r	e
w	x	y	n	w	o	l	d	k	q	e	d
i	j	n	o	u	i	o	c	a	e	r	p
u	o	l	g	h	z	a	a	e	n	i	s
n	l	h	w	k	l	m	n	r	e	h	i
a	t	a	v	w	x	y	t	b	e	a	t
a	t	r	e	y	b	j	f	t	g	g	e
t	s	m	f	j	h	k	f	d	r	t	r
b	a	g	t	h	g	u	a	c	o	h	e

allowed
awhile
believe
breakfast

brought
cannon
can't
caught

Thursday 10th June, 2021

Reading

Re-watch the video of The Three Billy Goats gruff (https://youtu.be/wYwunaYUS0Q) or use the story from Monday. Answer the following comprehension questions.

The Three Billy Goats Gruff **Questions**

1. Where did the three Billy Goats Gruff want to go?

_____

2. Write down one thing that the troll says over and over again.

_____

3. Who lived under the bridge?

_____

4. Which Billy Goat Gruff went first?

_____

5. What could the troll hear as the goats crossed the bridge?

_____

6. What did the first two goats say to the troll to make him wait?

_____

7. Do you like that the biggest goat butted the troll over the bridge? Why?

_____

_____

8. Which is your favourite part of the story?

_____

_____

Writing

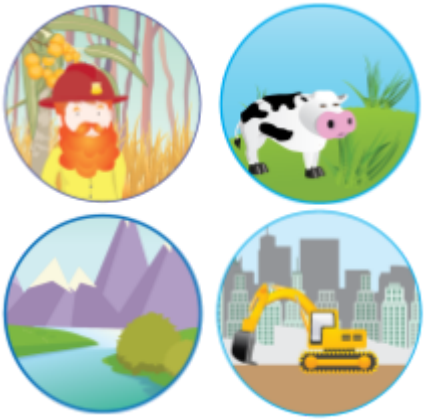

What Are Informative Texts?
Informative texts provide facts about a particular topic. Some of these topics might include people, places, animals and objects.

Types of Informative Texts
Some types of informative texts include:

- instructions
- information reports
- factual descriptions
- newspaper articles
- television documentaries.

Can you think of any other types of Informative texts?

_____

_____

Choose your favourite minibeast. Draw a picture in the middle and write 4 facts about it. One in each box.

Facts About _____

Fact 1		Fact 2
Fact 3		Fact 4

Maths

Warm up

Addition

Round 1	Round 2	Round 3
1. 12 + 1 =	1. 10 + 3 =	1. 32 + 1 =
2. 15 + 2 =	2. 11 + 3 =	2. 36 + 8 =
3. 18 + 2 =	3. 14 + 8 =	3. 29 + 7 =
4. 18 + 9 =	4. 16 + 4 =	4. 27 + 6 =
5. 19 + 6 =	5. 13 + 7 =	5. 31 + 4 =
6. 17 + 7 =	6. 18 + 1 =	6. 24 + 7 =
7. 10 + 8 =	7. 17 + 4 =	7. 22 + 8 =
8. 11 + 2 =	8. 19 + 1 =	8. 23 + 10 =
9. 16 + 5 =	9. 20 + 9 =	9. 28 + 9 =
10. 11 + 4 =	10. 21 + 4 =	10. 33 + 2 =
11. 17 + 3 =	11. 20 + 6 =	11. 30 + 5 =
12. 12 + 7 =	12. 23 + 6 =	12. 35 + 4 =
13. 10 + 3 =	13. 24 + 2 =	13. 21 + 3 =
14. 13 + 4 =	14. 16 + 5 =	14. 39 + 2 =
15. 12 + 5 =	15. 18 + 2 =	15. 34 + 9 =
16. 14 + 8 =	16. 17 + 8 =	16. 40 + 6 =
17. 19 + 1 =	17. 18 + 7 =	17. 37 + 5 =
18. 16 + 9 =	18. 19 + 9 =	18. 38 + 10 =
19. 13 + 6 =	19. 26 + 5 =	19. 26 + 3 =
20. 14 + 1 =	20. 24 + 8 =	20. 25 + 1 =
Time: _____	Time: _____	Time: _____
Errors: _____	Errors: _____	Errors: _____

2D Shapes

1. Watch this video about sides and vertices: https://www.youtube.com/watch?v=24Uv8Cl5hvI
   Sides are the straight lines and **vertices are the corners**.
2. Complete this worksheet about 2D shapes and their properties. Draw the shapes instead of cutting them out.

2D Shapes: Properties

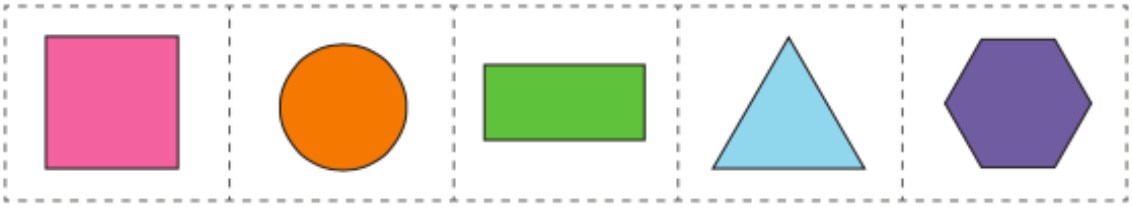

Cut out the shapes and match them to the correct description.

	6 straight sides 6 vertices This 2D shape is a _____
	3 straight sides 3 vertices This 2D shape is a _____
	No straight sides No vertices This 2D shape is a _____
	4 straight sides 4 vertices This 2D shape is a _____
	4 straight sides all the same length 4 vertices This 2D shape is a _____

twinkl visit twinkl.com

Inquiry

Design your own Minibeast - part 1

How many legs will it have? _____legs • Will it have wings? • Will it have wing coverings like beetles? • Will it have spinnerets? • How many eyes?	What will it eat? Is it a herbivore? Carnivore? Omnivore? How will it find food? What is in its habitat?	How will it defend itself? • Camouflage? • Bright Colouring? • Will it spray liquid? • Will it sting or bite?
Draw a detailed picture of a leg:- include hairs, joints, feet, claws... Draw the eyes ...	Draw and write your ideas -	Draw and write your ideas -
Tomorrow you will use this information to draw your minibeast - don't forget head, thorax, abdomen, wings, legs, mouth (fangs, proboscis, palps).		

Friday 11th June, 2021

Reading

Re-watch the video of The Three Billy Goats Gruff (https://youtu.be/wYwunaYUS0Q) or use the story from Monday.

Troll

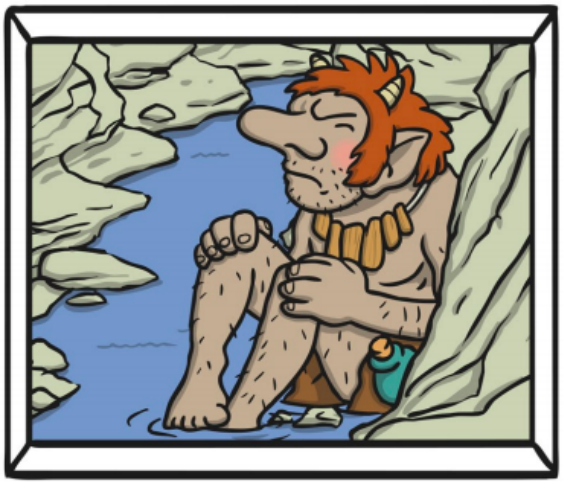

Circle some words that describe your character.

happy	clever	calm	evil	beautiful	rude	helpful
angry	furious	smart	handsome	honest	friendly	wicked
caring	kind	nasty	ugly	cross	shy	mean
pretty	sly	scary	moody	bold	fierce	horrible

Big goat

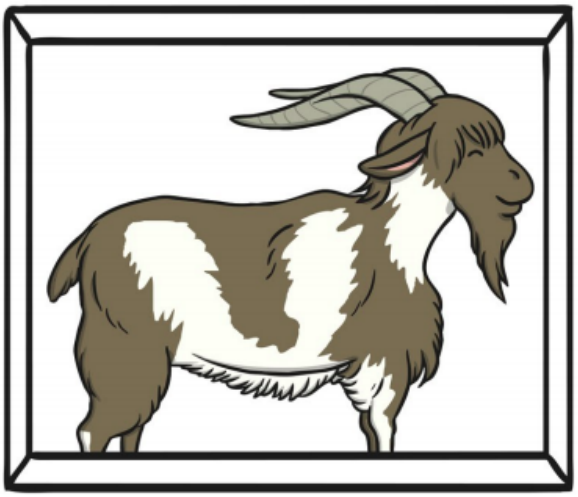

Circle some words that describe your character.

happy	clever	calm	evil	beautiful	rude	helpful
angry	furious	smart	handsome	honest	friendly	wicked
caring	kind	nasty	ugly	cross	shy	mean
pretty	sly	scary	moody	bold	fierce	horrible

Writing

Watch the Informational Writing For Kids video.

Answer these questions:

1. Why do people write informative texts?

   _____

2. What does 'non-fiction' mean?

   _____

3. What text features might you find in an informative text?

   _____

Put the facts about butterflies under the correct headings:

Butterflies

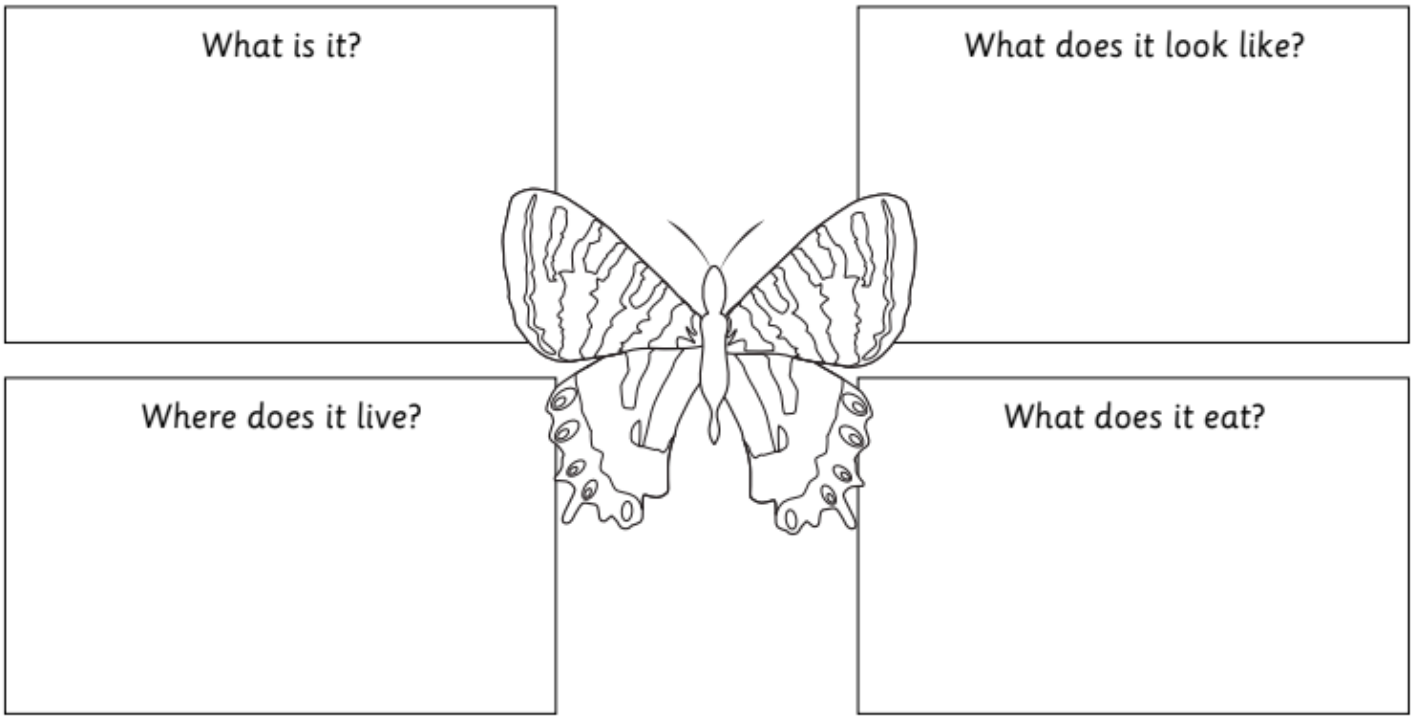

insects	taste receptors on their feet
near flowers and plants	sap from trees
nectar from flowers	hot or warm climates
four wings	cold blooded creatures

Subtraction

Round 1	Round 2	Round 3
1. 18 – 6 =	1. 13 – 3 =	1. 25 – 3 =
2. 12 – 8 =	2. 19 – 1 =	2. 36 – 5 =
3. 14 – 1 =	3. 10 – 5 =	3. 30 – 10 =
4. 15 – 2 =	4. 18 – 2 =	4. 37 – 2 =
5. 14 – 7 =	5. 20 – 5 =	5. 31 – 10 =
6. 17 – 3 =	6. 17 – 2 =	6. 38 – 3 =
7. 18 – 8 =	7. 19 – 6 =	7. 34 – 1 =
8. 15 – 4 =	8. 23 – 8 =	8. 26 – 9 =
9. 13 – 7 =	9. 11 – 4 =	9. 28 – 8 =
10. 10 – 9 =	10. 14 – 4 =	10. 32 – 9 =
11. 19 – 4 =	11. 21 – 9 =	11. 35 – 7 =
12. 16 – 6 =	12. 20 – 0 =	12. 29 – 6 =
13. 17 – 5 =	13. 16 – 7 =	13. 24 – 6 =
14. 11 – 3 =	14. 17 – 3 =	14. 33 – 1 =
15. 13 – 1 =	15. 18 – 5 =	15. 27 – 5 =
16. 12 – 2 =	16. 16 – 8 =	16. 40 – 8 =
17. 16 – 6 =	17. 26 – 1 =	17. 39 – 7 =
18. 11 – 5 =	18. 24 – 6 =	18. 22 – 2 =
19. 10 – 9 =	19. 24 – 9 =	19. 23 – 4 =
20. 19 – 4 =	20. 18 – 7 =	20. 21 – 4 =
Time: _____	Time: _____	Time: _____
Errors: _____	Errors: _____	Errors: _____

2D Shapes

Activity 1:

2D Shapes (A)

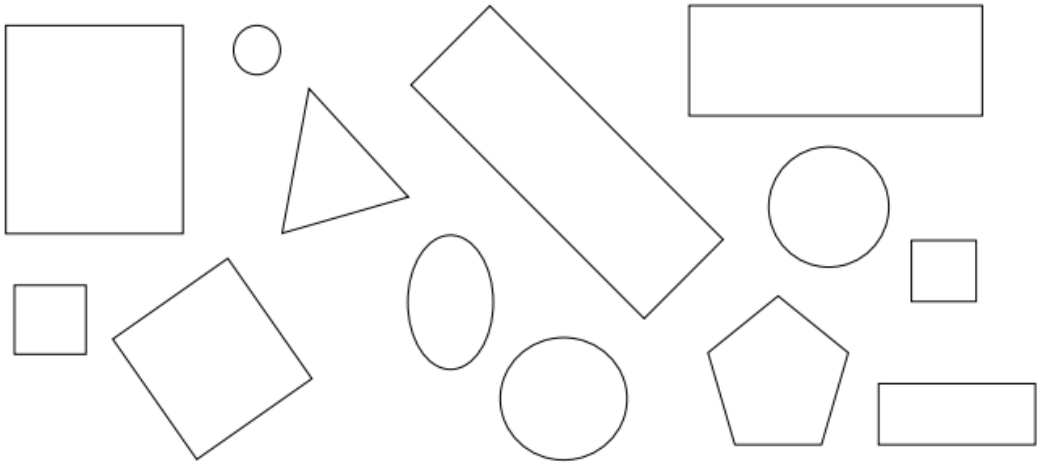

1 Colour the squares red, the rectangles blue and the circles green.

Activity 2:

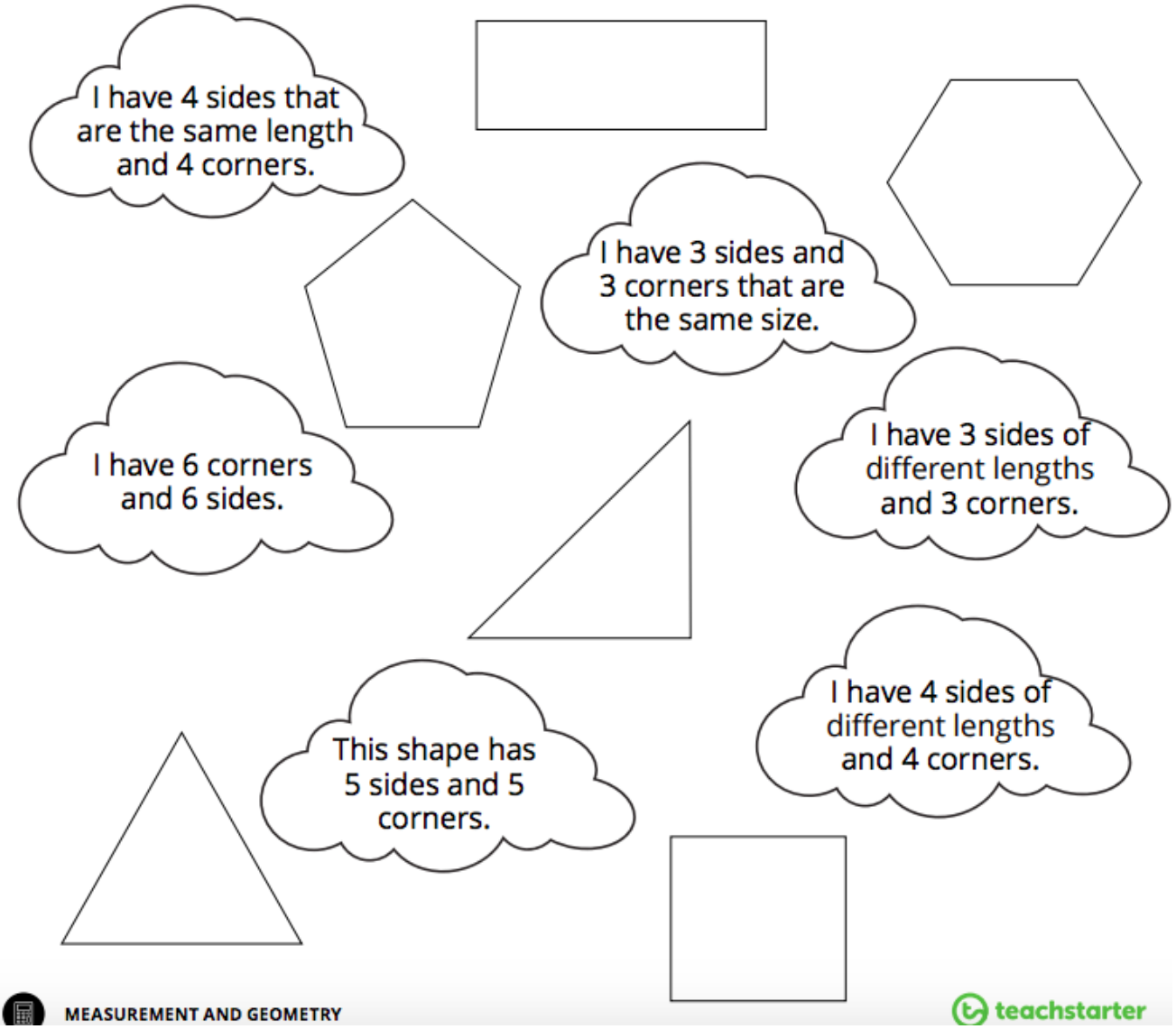

2 Colour each shape the same colour as its matching set of clues in the clouds.

Inquiry

Design your own Minibeast - part 2

Let's remember your plan from yesterday-		
How many legs? Wings? Spinnerets?	It eats... It finds food by....	It defends itself by...
Habitat - Think about how your minibeast moves in its habitat. Does it move quickly or stay still? Does it make a nest, hive, burrow or web? Does it live near its food? Draw what is in its habitat-		
Draw your minibeast. Don't forget segmented body - head, thorax, abdomen - eyes, wings, legs, mouth (fangs, proboscis, tongue, palps), stingers, spinnerets, etc.		