Holy Eucharist Catholic Primary School
1a Oleander Drive, St Albans South. VIC 3021
Phone: 8312 0900 Fax: 9366 8192
www.hestalbanssth.catholic.edu.au

Grade 1

Remote Learning Pack

Week Beginning - Monday 6th September 2021

Grade 1 - Term 3 Week 9 Remote Learning

Name: _____ Grade 1 _____

****Zoom session at 1pm daily unless your teacher is on-site. Check if your teacher has posted a Zoom link on your Class Story on ClassDojo.**

Term 3 Week 9	Literacy (45-60 minutes)	Numeracy (30-45 minutes)	Additional Learning Areas (30-45 minutes)
Monday 06/09/2021	**Reading** **Log on and select a book on Story Box Library** 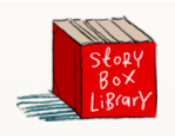 https://storyboxlibrary.com.au/ **Log in details:** Username: heps3021 Password: heps3021 **Log on to PM eCollection using your individual login details (provided by your teacher) and select a book to read** https://app.pmecollection.com.au/ ****Today you are to write a Book Review about the book you have read.** ***(**Refer to page 1)*** ***You may be asked by your teacher later this week to share your book response on a Zoom session :-)	**Number** **Hundreds Board Mystery Picture 6** *****(Refer to page 3)*** Colour in the number squares the correct colour based on the instructions above the chart. What mystery picture did you make?	**Well-Being** **Grit & Persistence** Sometimes things we want take a lot of work. Watch this story about Peep and the sunflower seed (8:50). Click the YouTube link: https://www.youtube.com/watch?v=Yxs7P7LWzDg When other people told Peep to give up, he worked harder. What's something you are working hard for? _____ Write down three ways you can stay positive when things get tough: **1.** _____ **2.** _____ **3.** _____ 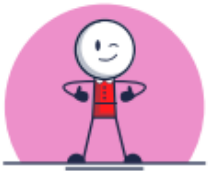
	Writing **Jack and the Beanstalk**	**Fractions** **Finding Half** ***(**Refer to page 4)***	

	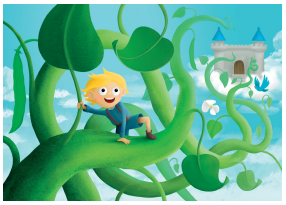 Read the story of Jack and the Beanstalk ***(**Refer to page 2)*** Or watch the video: https://www.youtube.com/watch?v=-qxtmahpBwM Identify the setting, characters, problem and resolution in the story. Use these sentence starters to help you. *The story took place…* *The characters in the story were…* *The problem in the story was…* *The problem was solved by…* Draw a picture of the setting, characters, problem and resolution under each sentence.	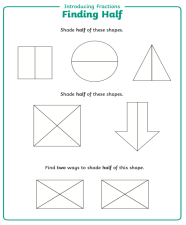 1. Shade half of these shapes. 2. Now find two ways to shade half of the shape.	
Tuesday 07/09/2021	**<u>Reading</u>** **Log on and select a book on Story Box Library** 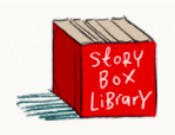 https://storyboxlibrary.com.au/ **<u>Log in details:</u>** <u>Username:</u> heps3021 <u>Password:</u> heps3021 **Log on to PM eCollection using your individual login details (provided by your teacher) and select a book to read** https://app.pmecollection.com.au/ ****Talk to a family member about what you have read today.**	**<u>Number</u>** **Hundreds Board Mystery Picture 7** *****(Refer to page 5)*** Colour in the number squares the correct colour based on the instructions above the chart. What mystery picture did you make?	**<u>Specialists</u>** **Complete your Specialist Activities for:** **Art** **LOTE (Chinese)** **Sport** **Music** **Digital Technology** *****(Refer to pages 6-12).***

Wednesday 08/09/2021

Reading

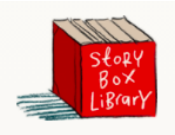

Log on and select a book on Story Box Library

https://storyboxlibrary.com.au/

Log in details:
Username: heps3021
Password: heps3021

Log on to PM eCollection using your individual login details (provided by your teacher) and select a book to read

https://app.pmecollection.com.au/

****Talk to a family member about what you have read today.**

Number

Hundreds Board Mystery Picture 8

*****(Refer to page 14)***

Colour in the number squares the correct colour based on the instructions above the chart.

What mystery picture did you make?

Inquiry

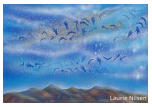

INDIGENOUS WEATHER INVESTIGATION

Watch the BTN video to learn about about Indigenous Seasons https://www.abc.net.au/btn/classroom/indigenous-seasons/10522128

Click on the following link to access the **Indigenous Weather Knowledge** website: http://www.bom.gov.au/iwk/

Select an indigenous community to investigate. Click on the community name on the map to learn about their seasons, the months each season occurs, what happens in each season and the weather symbol that represents each season.

Record this information into the **Indigenous Weather Investigation** sheet (depending on the indigenous community you choose, you may not need to fill up the whole table)

*****(Refer to page 16)***

Writing

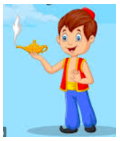

If you found a magic lamp with a genie that granted wishes, what 3 things would you wish for and why?

Fractions

Finding Half

*****(Refer to page 15)***

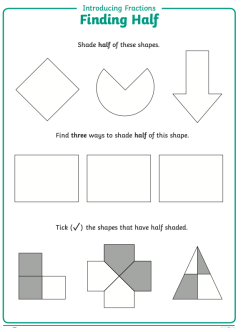

1. Shade half of these shapes.
2. Now find three ways to shade half of this shape.
3. Tick the shapes that have half shaded

Editing

Write out 'What's Hiding' and 'What Am I' correctly, putting capital letters and full stops where needed and fixing up any spelling mistakes.

*****(Refer to page 13)***

Thursday 09/09/2021

Reading

Log on and select a book on Story Box Library

https://storyboxlibrary.com.au/

Log in details:
Username: heps3021
Password: heps3021

Log on to PM eCollection using your individual login details (provided by your teacher) and select a book to read

https://app.pmecollection.com.au/

****Talk to a family member about what you have read today.**

Number

Hundreds Board Mystery Picture 9

*****(Refer to page 18)***

Colour in the number squares the correct colour based on the instructions above the chart.

What mystery picture did you make?

Religion

When God Made You

Watch the video:
Book: When God Made You
Written by: Paul Turner
https://www.youtube.com/watch?v=RF90Pn6C-Ug

What Makes Me Special?

*****(Refer to page 20)***

Write down, draw, or stick pictures on the star of all the things that make you special.

Then, cut the star out and put it somewhere you will see it every day to remind yourself of all the good things you do.

Writing

Complete the sentence starter

Write 3 or more sentences about what makes your school special.

Choose one of the sentence starters and complete it.

**What makes my school special is….*
**My school is special because…*
**Holy Eucharist is special to me because….*

*Draw a picture of you and your school.

Fractions

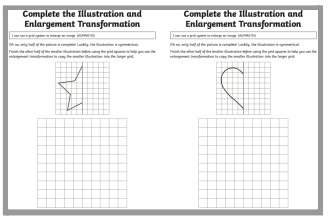

Draw the other half of the picture

*****(Refer to page 19)***

Oh no! Only half of the picture is complete! Luckily, the illustration is symmetrical.

Finish the other half of the smaller illustration before using the grid squares to help you use the enlargement transformation to copy the smaller illustration into the larger grid.

	Handwriting ***(Refer to page 17)*** Complete the handwriting page about Spring. Don't forget to complete the last sentence.		
Friday 10/09/2021	**Reading** **Log on and select a book on Story Box Library** 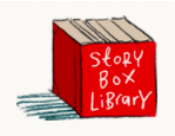 https://storyboxlibrary.com.au/ **Log in details:** Username: heps3021 Password: heps3021 **Log on to PM eCollection using your individual login details (provided by your teacher) and select a book to read** https://app.pmecollection.com.au/ ****Talk to a family member about what you have read today.**	**Number** **Hundreds Board Mystery Picture 10** ***(Refer to page 21)*** Colour in the number squares the correct colour based on the instructions above the chart. What mystery picture did you make?	**Reflection** 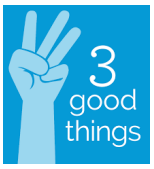 Write down three good things that happened this week and draw a picture of each thing. **1.** _____ **2.** _____ **3.** _____
	Creative Writing 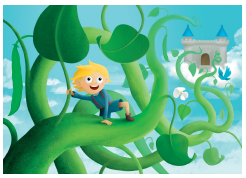 You have been hired as an author to change the ending of the story, **'Jack and the Beanstalk'**. For example: In the end Jack asked the giant to come down the beanstalk with him and live with him and his mother. Jack and the giant became friends and lived happily ever after.	**Fractions** **Draw the other half of the picture** ***(Refer to page 22)*** Oh no! Only half of the picture is complete! Luckily, the illustration is symmetrical. Finish the other half of the smaller illustration before using the grid squares to help you use the enlargement transformation to copy the smaller illustration into the larger grid.	

	*Draw a picture to go with your writing.	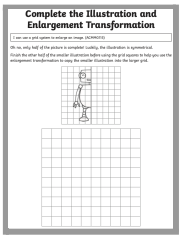 **Complete the Illustration and Enlargement Transformation** I can use a grid system to enlarge an image. (ACMMG072) Ok, so, only half of the picture is complete! Luckily, the illustration is symmetrical. Finish the other half of the smaller illustration before using the grid squares to help you use the enlargement transformation to copy the smaller illustration into the larger grid.

My Book Review

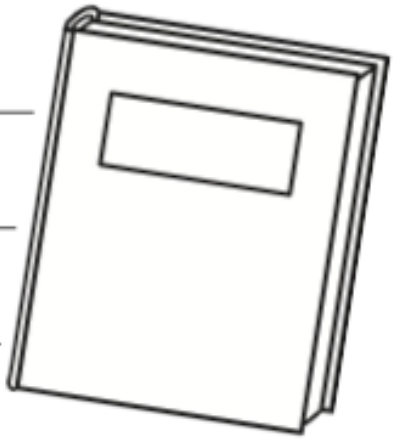

Name: _____

Date: _____

Book Title: _____

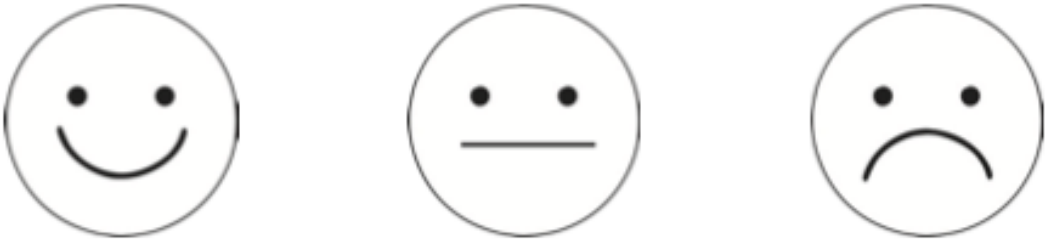

How did you feel about this book?

Now draw your favourite part of the book.

The Story of Jack and the Beanstalk

Jack and the beanstalk

Short story

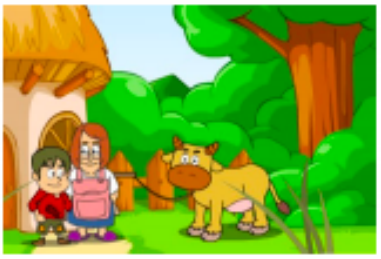

Once upon a time there was a boy called Jack. He lived with his mother. They were very poor. All they had was a cow.

One morning, Jack's mother told Jack to take their cow to market and sell her. On the way, Jack met a man. He gave Jack some magic beans for the cow.

Jack took the beans and went back home. When Jack's mother saw the beans she was very angry. She threw the beans out of the window.

The next morning, Jack looked out of the window. There was a giant beanstalk. He went outside and started to climb the beanstalk.

He climbed up to the sky through the clouds. Jack saw a beautiful castle. He went inside.

Jack heard a voice. 'Fee, fi, fo, fum!' Jack ran into a cupboard.

An enormous giant came into the room and sat down. On the table there was a hen and a golden harp.

'Lay!' said the giant. The hen laid an egg. It was made of gold. 'Sing!' said the giant. The harp began to sing. Soon the giant was asleep.

Jack jumped out of the cupboard. He took the hen and the harp. Suddenly, the harp sang, 'Help, master!'

The giant woke up and shouted, 'Fee, fi, fo, fum!' Jack ran and started climbing down the beanstalk. The giant came down after him.

Jack shouted, 'Mother! Help!' Jack's mother took an axe and chopped down the beanstalk. The giant fell and crashed to the ground. Nobody ever saw him again.

With the golden eggs and the magic harp, Jack and his mother lived happily ever after.

Mystery Picture 6

Black: 34, 37, 63, 68, 74, 75, 76, 77

Yellow: 4, 5, 6, 7, 13, 14, 15, 16, 17, 18, 22, 23, 24, 25, 26, 27, 28, 29, 31, 32, 33, 35, 36, 38, 39, 40, 41, 42, 43, 44, 45, 46, 47, 48, 49, 50, 51, 52, 53, 54, 55, 56, 57, 58, 59, 60, 61, 62, 64, 65, 66, 67, 69, 70, 72, 73, 78, 79, 83, 84, 85, 86, 87, 88, 94, 95, 96, 97

1	2	3	4	5	6	7	8	9	10
11	12	13	14	15	16	17	18	19	20
21	22	23	24	25	26	27	28	29	30
31	32	33	34	35	36	37	38	39	40
41	42	43	44	45	46	47	48	49	50
51	52	53	54	55	56	57	58	59	60
61	62	63	64	65	66	67	68	69	70
71	72	73	74	75	76	77	78	79	80
81	82	83	84	85	86	87	88	89	90
91	92	93	94	95	96	97	98	99	100

Finding Half

Shade **half** of these shapes.

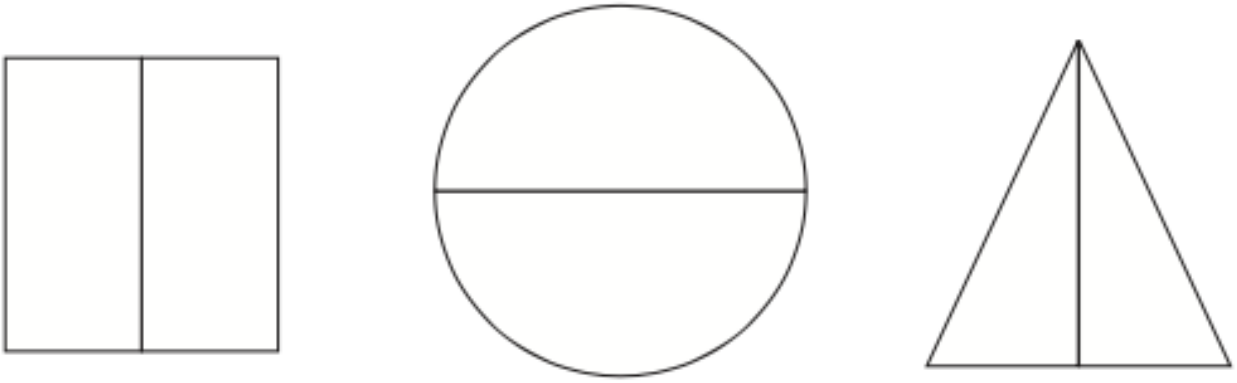

Shade **half** of these shapes.

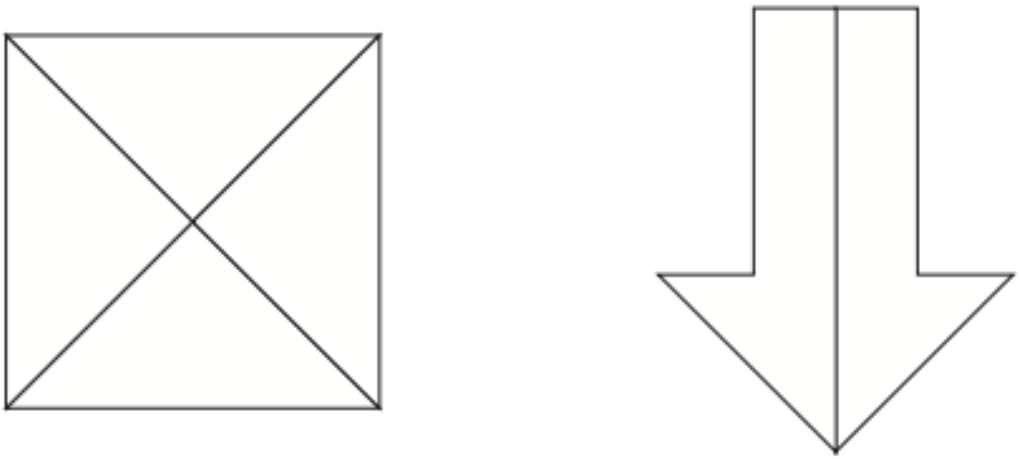

Find **two** ways to shade **half** of this shape.

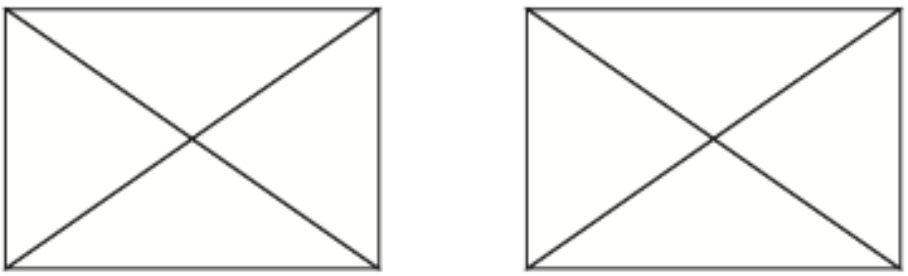

Mystery Picture 7

Brown: 75, 76, 85, 86, 95, 96

Red: 14, 18, 33, 37, 56

Green: 3, 4, 5, 6, 7, 8, 12, 13, 15, 16, 17, 19, 21, 22, 23, 24, 25, 26, 27, 28, 29, 30, 31, 32, 34, 35, 36, 38, 39, 40, 41, 42, 43, 44, 45, 46, 47, 48, 49, 50, 52, 53, 54, 55, 57, 58, 59, 63, 64, 65, 66, 67, 68

1	2	3	4	5	6	7	8	9	10
11	12	13	14	15	16	17	18	19	20
21	22	23	24	25	26	27	28	29	30
31	32	33	34	35	36	37	38	39	40
41	42	43	44	45	46	47	48	49	50
51	52	53	54	55	56	57	58	59	60
61	62	63	64	65	66	67	68	69	70
71	72	73	74	75	76	77	78	79	80
81	82	83	84	85	86	87	88	89	90
91	92	93	94	95	96	97	98	99	100

Holy Eucharist Catholic Primary School

1a Oleander Drive, St Albans South. VIC 3021

Phone: 8312 0900 Fax: 9366 8192

www.hestalbanssth.catholic.edu.au

GRADES 1 and 2

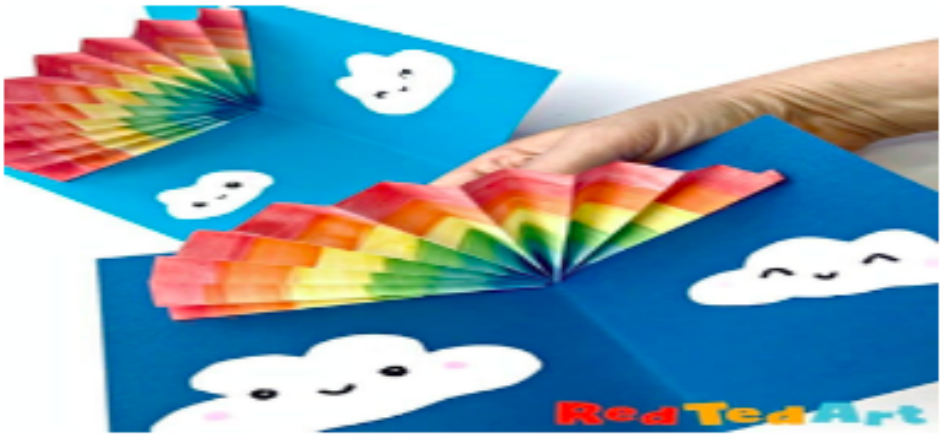

Learning Intentions: This week we will learn to make a pop-up card on the topic- 'Seasons'

Please watch the step-by-step video to follow the instructions.

https://www.redtedart.com/pop-up-rainbow-card/

Materials :

You will need:
White/blue A4 paper
Coloured markers or pencils
Scissors
Glue stick

Activity for both Grade 1 and 2

- If you don't have any dark blue paper, use white paper, and stick your coloured rainbow on it.
- Make your clouds with any colour. You can draw and colour blue clouds on white piece of paper. See if the teachers might be able to help and give you a white printing paper because you are making a card.

GRADE 1

If you want to do the above activity you can try making a card too.

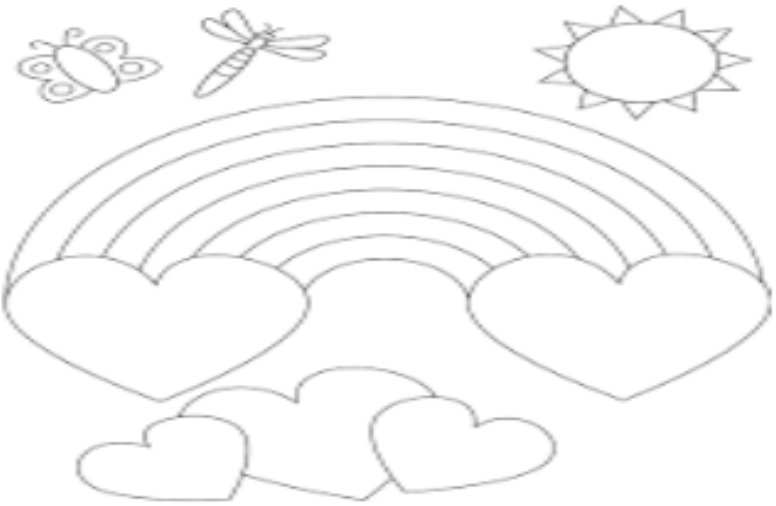

If you want something easy, then you may draw and colour the rainbow and turn the hearts into clouds

Name: _____ Class: _____ Date: _____

Activity 1: What is your favourite sport? （answer in Chinese）

_____

Activity 2:

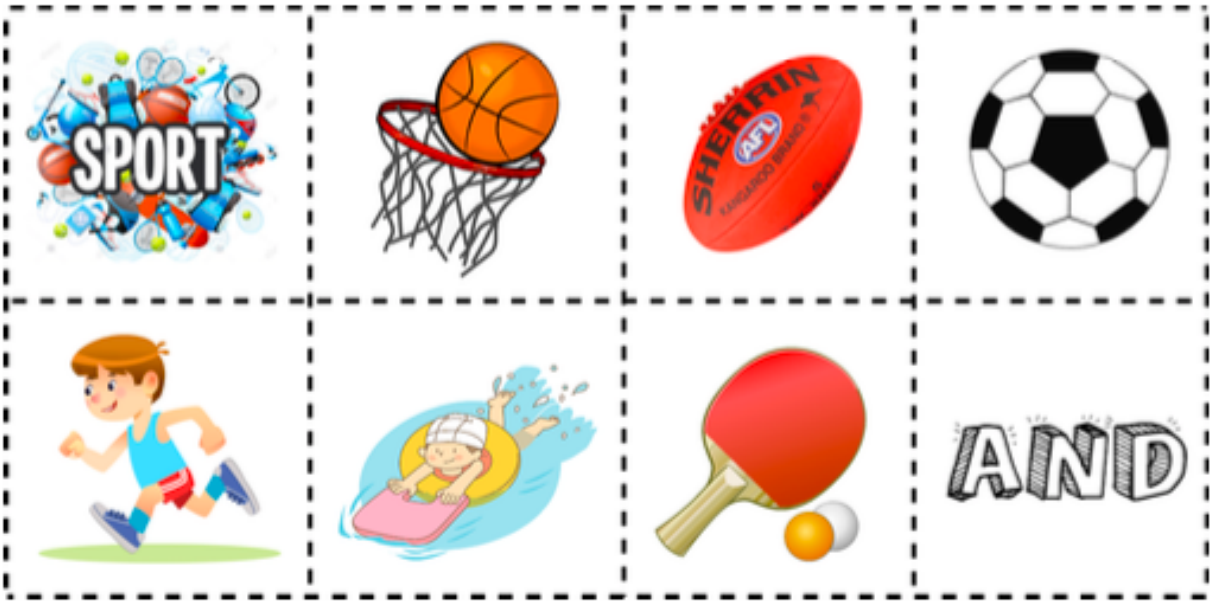

cut and paste the images to match the Chinese words.

gǎn lǎn qiú	yóu yǒng	hé	pǎo bù
lán qiú	yùn dòng	zú qiú	pīng pāng qiú

HOLY EUCHARIST SCHOOL
1A Oleander Drive St Albans South
Ph: 8312-0900

Week 9 Prep, 1 & 2 Physical Education Remote Learning

Hello Prep, Grade 1 and 2 students, parents and carers,

Here are the Week 9 activities, students can access the websites using a device. Some activities require sports equipment, use something from around the house that would do the same job as the sports equipment. You need a small space to do most of these activities, if you have outdoor space then use that.

PARENTS:

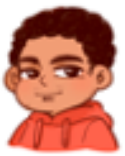

If you don't have access to a digital device or internet, go for a bike ride, walk, little jog, kick to kick with siblings or adults (if weather permits).

UPLOAD ONE OR TWO PHOTOS ON TO THE FOLDER NAMED (Week 8 PE Task)

Students and Parents, please don't hesitate to contact me for any help or support on: heribert.herrera@hestalbanssth.catholic.edu.au

Stay Safe and take care.
Mr. Herrera Physical Education Teacher.

Warm-Up 5 Minutes I'm learning to warm-up correctly. • **Learning Intention:** I'm learning to warm-up correctly.	**Equipment:** • Water Bottle • Yoga mat (if you have one) • Space to exercise Warm Up Video: Link:Warm-Up exercises :)

	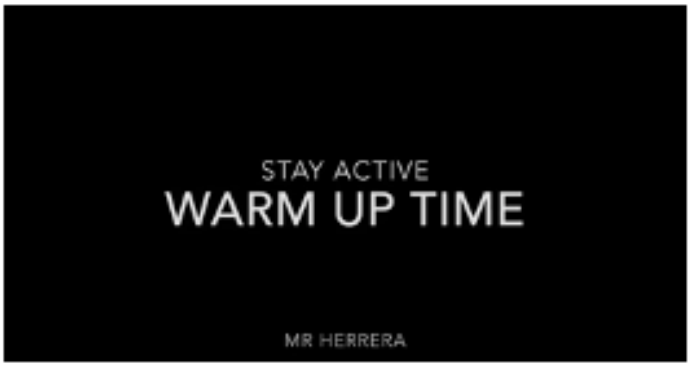
Activity or Skill **Yoga Sessions** **Learning Intention:** • I'm learning to follow instructions and have fun.	**ACTIVITY Link:** **PAW PATROL Fitness Challenge | PE + Funny JOKES and a real DOG!** 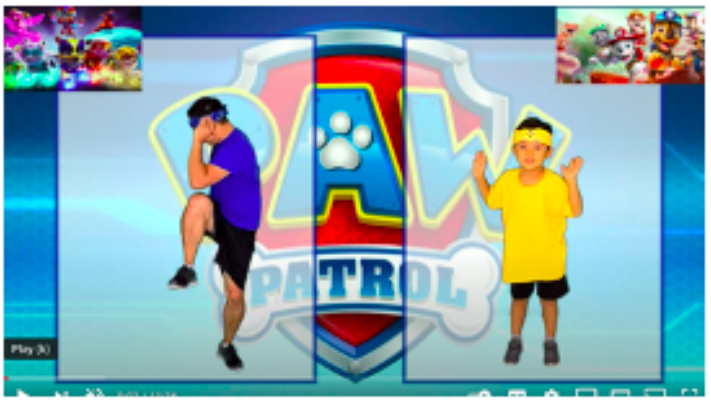
Warm-Down **Learning Intention:** • I'm learning to sit still during this five minute meditation.	**Warm down for 5 to 10 minutes:** Link:Be the Pond | Cosmic Kids Zen Den - Mindfulness for kids 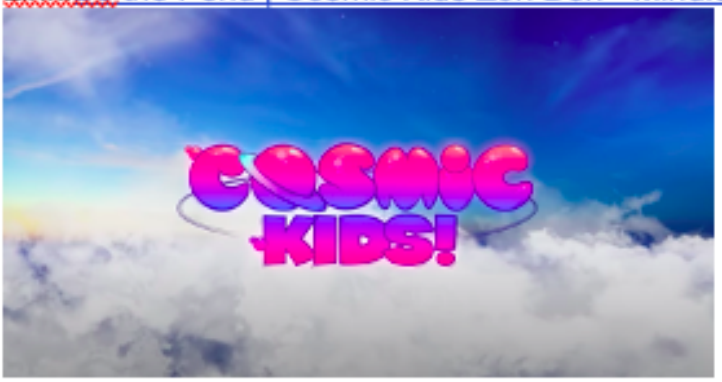

Music Term 3 Week 9

Gr. 1 & 2

THE ORCHESTRA - THE CONDUCTOR

Watch some characters from Sesame Street meet a conductor!

https://www.youtube.com/watch?v=MJ4UGtDLLYc

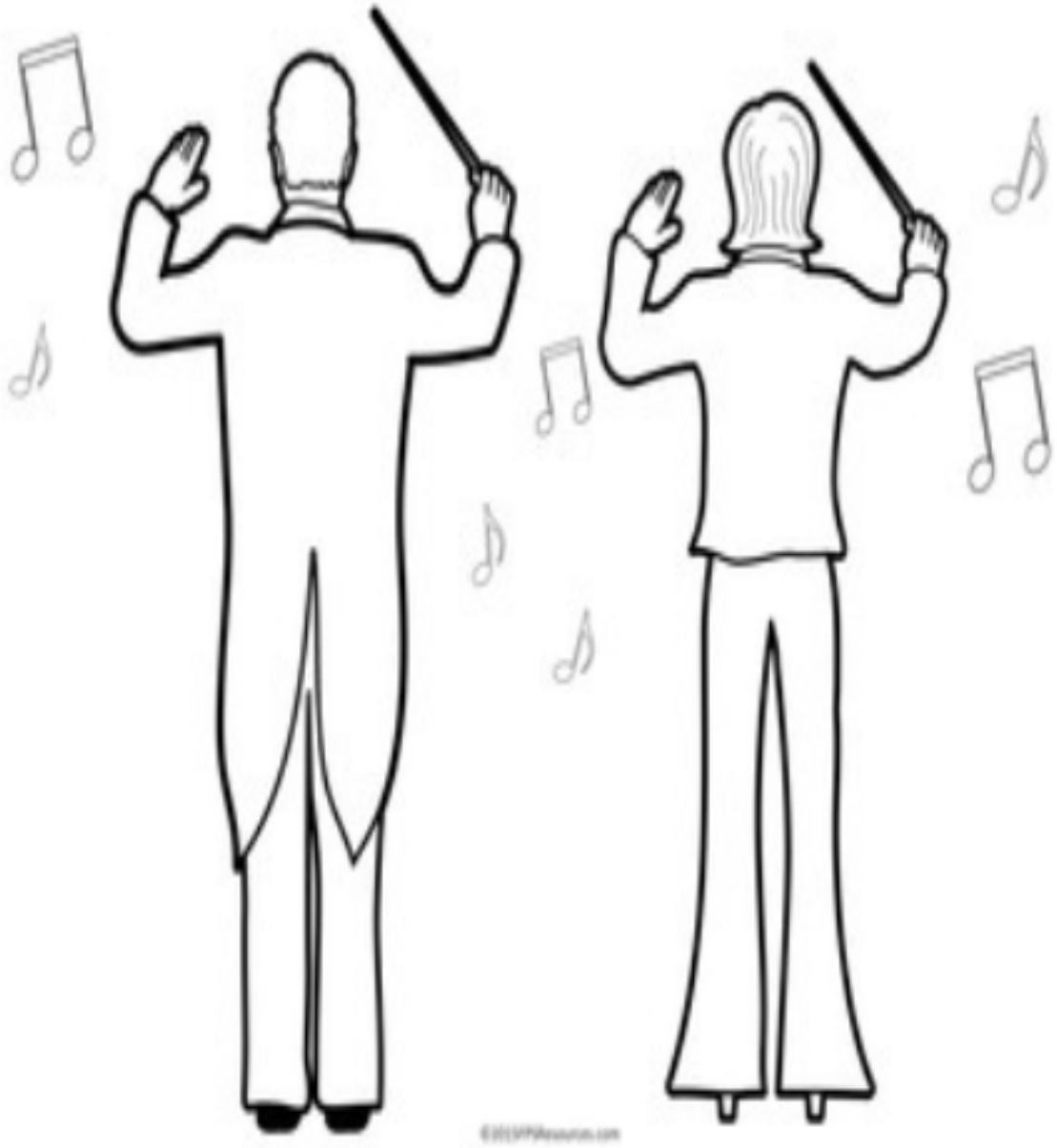

Now colour the conductors and draw some instruments in front of them.

Prep and Ones Digital Technology: Term 3 Week 9 - UNPLUGGED CODING

NAME_____ **GRADE** _____

Directions: Help the Fuzz get through the maze by drawing the missing arrows to tell the fuzz which way to roll to get to the end of the maze.

Example:

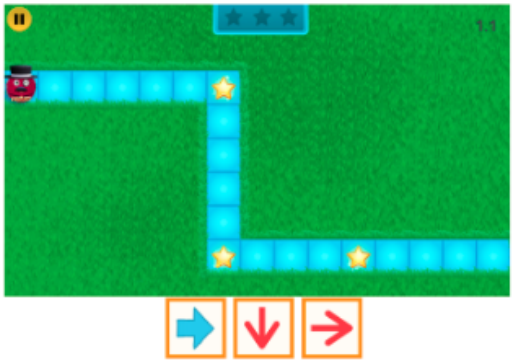

Now you try!

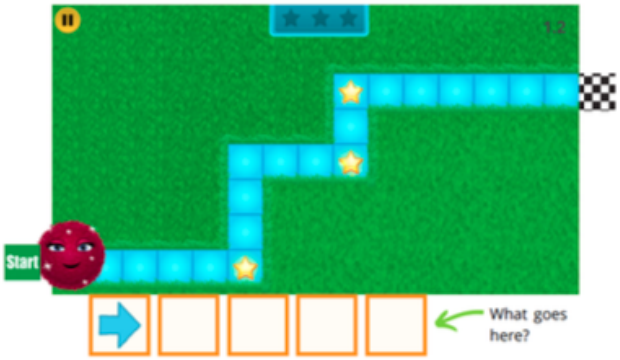

Directions: One of the Fuzzes has the correct code to solve the maze. **Circle** the fuzz with the **correct code**!

Example:

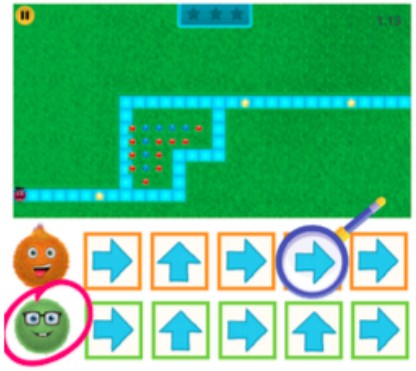

Now You Try!

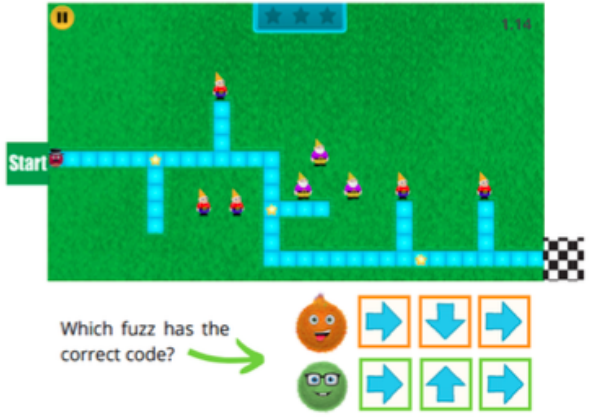

If this, then that

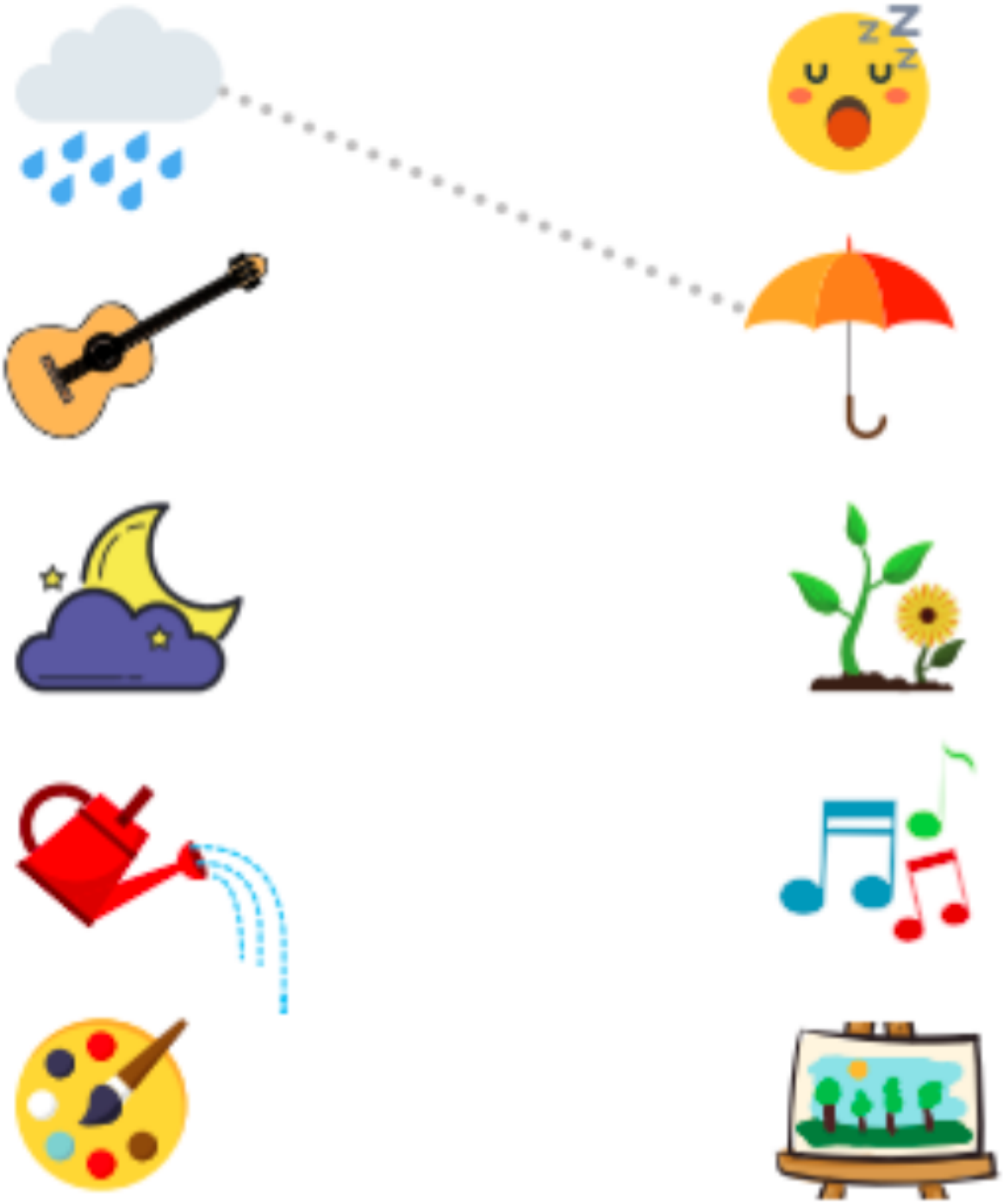

Directions:

Draw a line from the condition on the left to the matching conclusion on the right!

If this...

then that.

11 What's Hiding?

there is somthing hiding under that rock. Do you know wat it is

Find 2 spelling mistakes.
Add 1 capital letter and 1 question mark.

teachstarter

12 What Am I?

i have a really loong neck and i like to eat leaves. What do you thinnk I might be

Find 2 spelling mistakes.
Add 2 capital letters and 1 question mark.

teachstarter

Mystery Picture 8

Yellow: 55, 56

Blue: 1, 2, 3, 8, 9, 10, 11, 12, 19, 20, 21, 30, 31, 34, 37, 40, 41, 50, 51, 60, 61, 62, 69, 70, 71,80

Black: 4, 5, 6, 7, 13, 14, 15, 16, 17, 18, 22, 25, 26, 29, 32, 35, 36, 39, 42, 43, 44, 45, 46, 47, 48, 49, 52, 53, 54, 57, 58, 59, 63, 64, 65, 66, 67, 68, 72, 73, 78, 79, 81, 82, 89, 90, 91, 100

1	2	3	4	5	6	7	8	9	10
11	12	13	14	15	16	17	18	19	20
21	22	23	24	25	26	27	28	29	30
31	32	33	34	35	36	37	38	39	40
41	42	43	44	45	46	47	48	49	50
51	52	53	54	55	56	57	58	59	60
61	62	63	64	65	66	67	68	69	70
71	72	73	74	75	76	77	78	79	80
81	82	83	84	85	86	87	88	89	90
91	92	93	94	95	96	97	98	99	100

Finding Half

Shade **half** of these shapes.

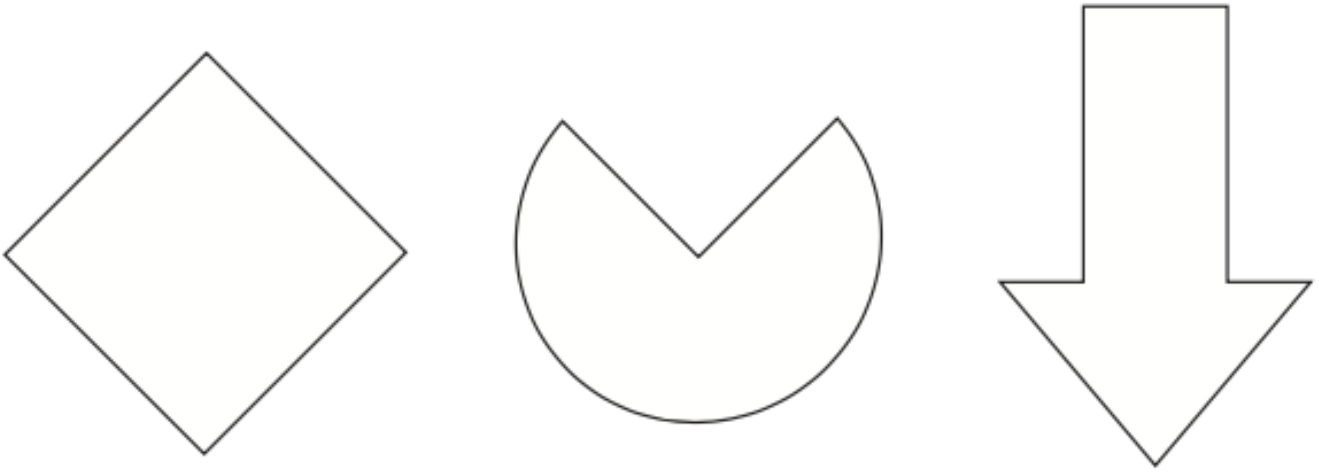

Find **three** ways to shade **half** of this shape.

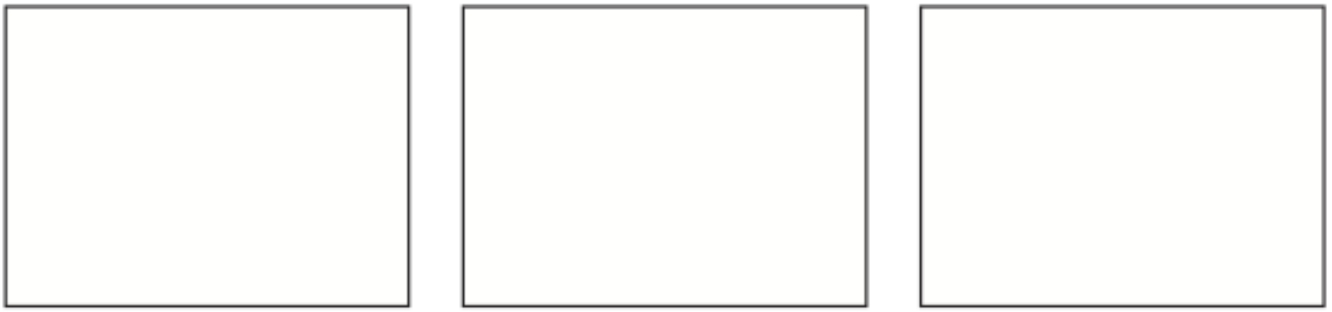

Tick (✓) the shapes that have half shaded.

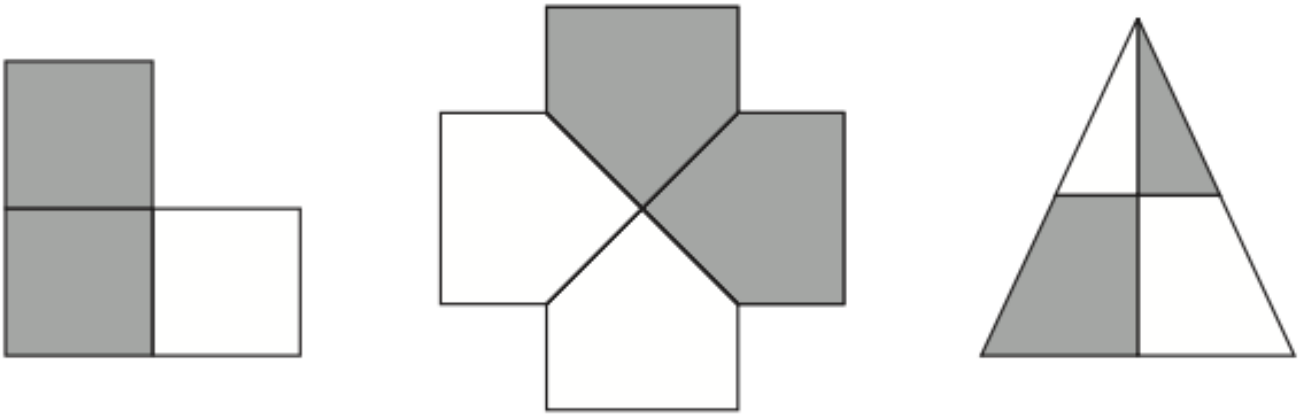

Indigenous Weather Investigation

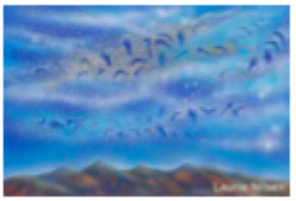

Indigenous community name: _____

This community has _____ seasons.

Season:	Months:	What Happens:	Weather Symbol:
Season:	Months:	What Happens:	Weather Symbol:
Season:	Months:	What Happens:	Weather Symbol:
Season:	Months:	What Happens:	Weather Symbol:
Season:	Months:	What Happens:	Weather Symbol:
Season:	Months:	What Happens:	Weather Symbol:

Spring spring Spring

The flowers bloom in spring.

In spring, it starts to get warmer.

Spring is

TeachStarter.com

Mystery Picture 9

Orange: 53, 54, 55, 56, 57, 58, 64, 65, 66, 67, 75, 76

Green: 1, 2, 3, 8, 9, 10, 11, 12, 19, 20, 21, 30, 62, 63, 68, 69, 71, 72, 73, 78, 79, 80, 81, 82, 89, 90, 91, 100

Blue: 74, 77, 83, 88, 92, 93, 98, 99

Yellow: 4, 5, 6, 7, 13, 14, 15, 16, 17, 18, 22, 29, 31, 32, 39, 40, 41, 42, 49, 50, 51, 52, 59, 60, 61, 70

Red: 84, 85, 86, 87, 94, 95, 96, 97

Black: 23, 24, 25, 26, 27, 28, 33, 35, 36, 38, 43, 44, 45, 46, 47, 48

Black circle: 34, 37

Add a smile to the picture.

1	2	3	4	5	6	7	8	9	10
11	12	13	14	15	16	17	18	19	20
21	22	23	24	25	26	27	28	29	30
31	32	33	34	35	36	37	38	39	40
41	42	43	44	45	46	47	48	49	50
51	52	53	54	55	56	57	58	59	60
61	62	63	64	65	66	67	68	69	70
71	72	73	74	75	76	77	78	79	80
81	82	83	84	85	86	87	88	89	90
91	92	93	94	95	96	97	98	99	100

Complete the Illustration and Enlargement Transformation

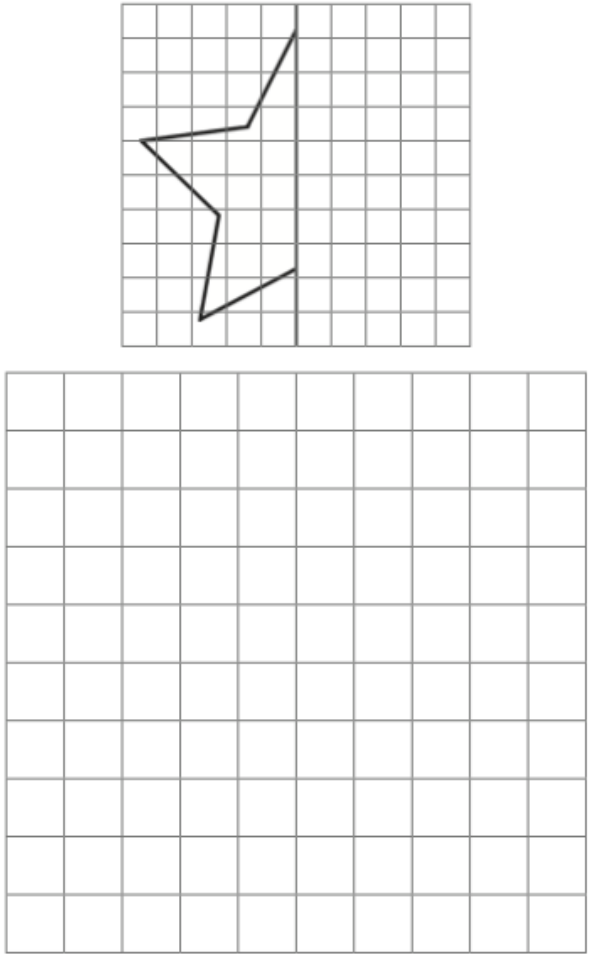

I can use a grid system to enlarge an image. (ACMMG115)

Oh no, only half of the picture is complete! Luckily, the illustration is symmetrical.

Finish the other half of the smaller illustration before using the grid squares to help you use the enlargement transformation to copy the smaller illustration into the larger grid.

Complete the Illustration and Enlargement Transformation

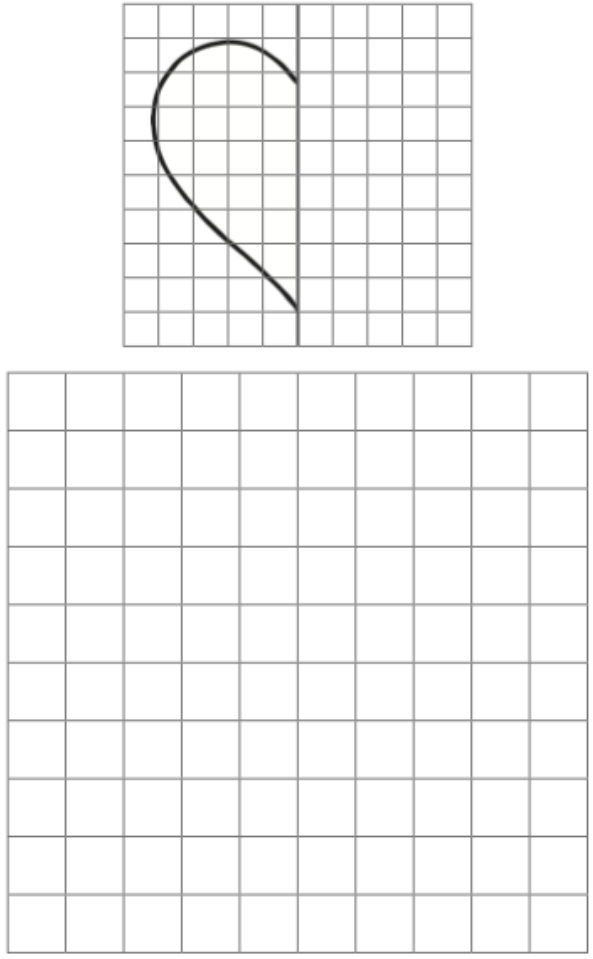

I can use a grid system to enlarge an image. (ACMMG115)

Oh no, only half of the picture is complete! Luckily, the illustration is symmetrical.

Finish the other half of the smaller illustration before using the grid squares to help you use the enlargement transformation to copy the smaller illustration into the larger grid.

What Makes Me Special?

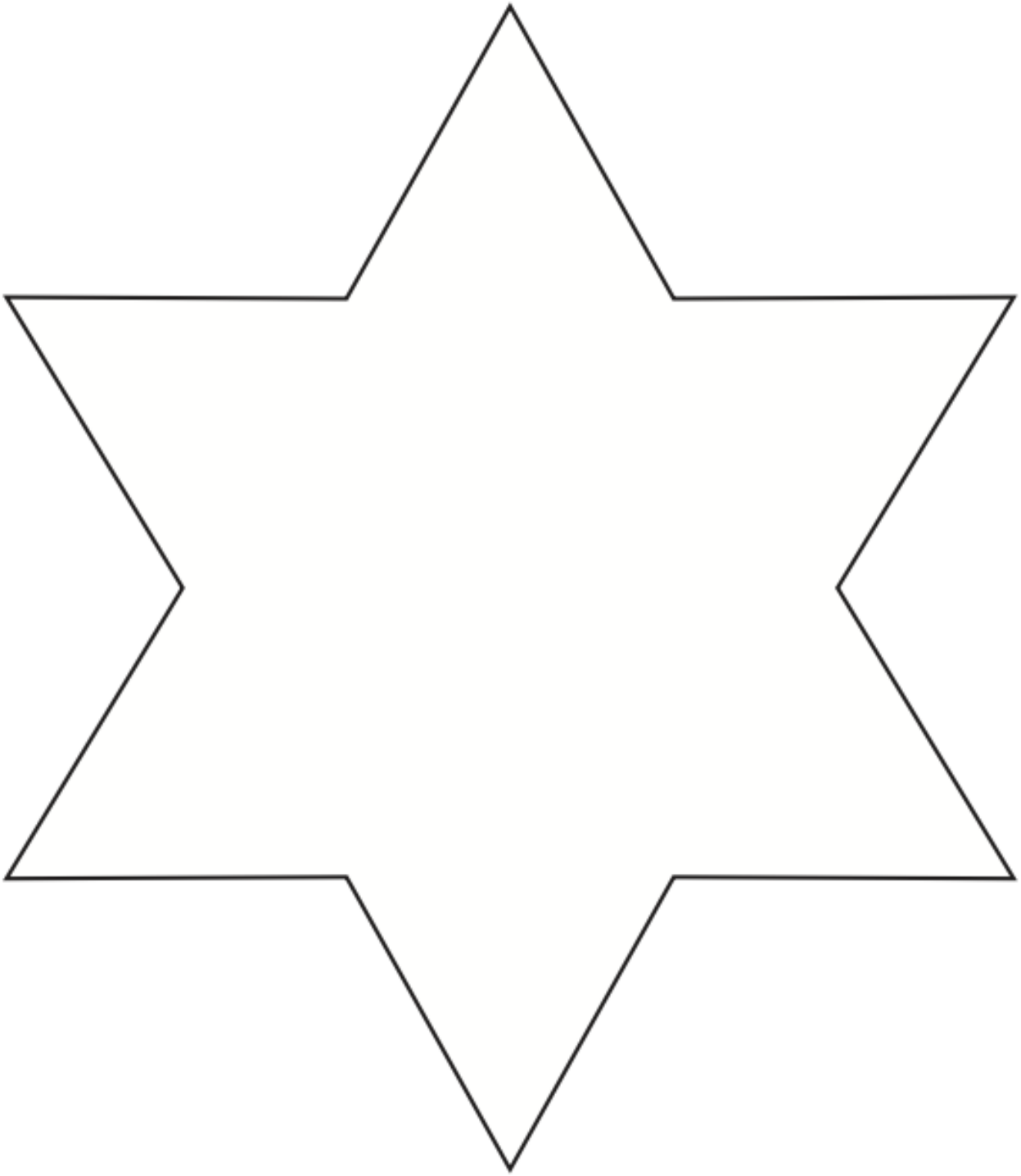

Write down, draw, or stick pictures on the star of all the things that make you special.

Then, cut the star out and put it somewhere you will see it every day to remind yourself of all the good things you do.

visit twinkl.com

Mystery Picture 10

Black: 25, 26, 32, 35, 36, 39, 42, 45, 46, 49, 55, 56, 65, 66, 73, 75, 76, 78, 83, 85, 86, 88, 95, 96

Yellow: 33, 38, 43, 48, 72, 79, 82, 89

Light blue: 61, 62, 63, 64, 67, 68, 69, 70, 71, 74, 77, 80, 81, 84, 87, 90, 92, 93, 98, 99

Dark blue: 22, 23, 28, 29, 31, 34, 37, 40, 41, 44, 47, 50, 52, 53, 54, 57, 58, 59

Add black antennae to the picture.

1	2	3	4	5	6	7	8	9	10
11	12	13	14	15	16	17	18	19	20
21	22	23	24	25	26	27	28	29	30
31	32	33	34	35	36	37	38	39	40
41	42	43	44	45	46	47	48	49	50
51	52	53	54	55	56	57	58	59	60
61	62	63	64	65	66	67	68	69	70
71	72	73	74	75	76	77	78	79	80
81	82	83	84	85	86	87	88	89	90
91	92	93	94	95	96	97	98	99	100

Complete the Illustration and Enlargement Transformation

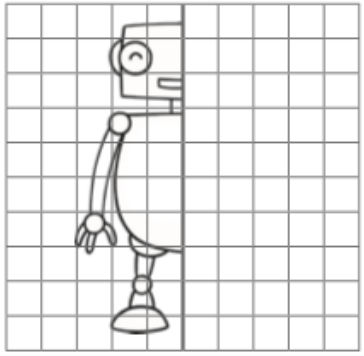

I can use a grid system to enlarge an image. (ACMMG115)

Oh no, only half of the picture is complete! Luckily, the illustration is symmetrical.

Finish the other half of the smaller illustration before using the grid squares to help you use the enlargement transformation to copy the smaller illustration into the larger grid.

Complete the Illustration and Enlargement Transformation

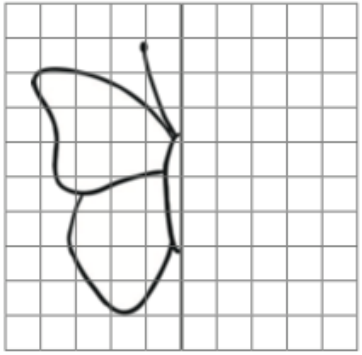

I can use a grid system to enlarge an image. (ACMMG115)

Oh no, only half of the picture is complete! Luckily, the illustration is symmetrical.

Finish the other half of the smaller illustration before using the grid squares to help you use the enlargement transformation to copy the smaller illustration into the larger grid.